Spatial Relations

WHICH DIRECTION?

Circle all the arrows pointing in the same direction as this arrow.

Border from the Pond http://frompondblogspot.com
Border from Krista Wallden https://www.teacherspayteachers.com/Store/Krista-Wallden
Graphics by I Teach What's Your Superpower
https://www.teacherspayteachers.com/Store/I-Teach-Whats-Your-Superpower-Megan-Favre
Copyright ©2016 Tools to Grow®, Inc. All rights reserved.

Tools to Grow®
www.ToolsToGrowOT.com

Spatial Relations

WHICH DIRECTION?? – LEVEL 1

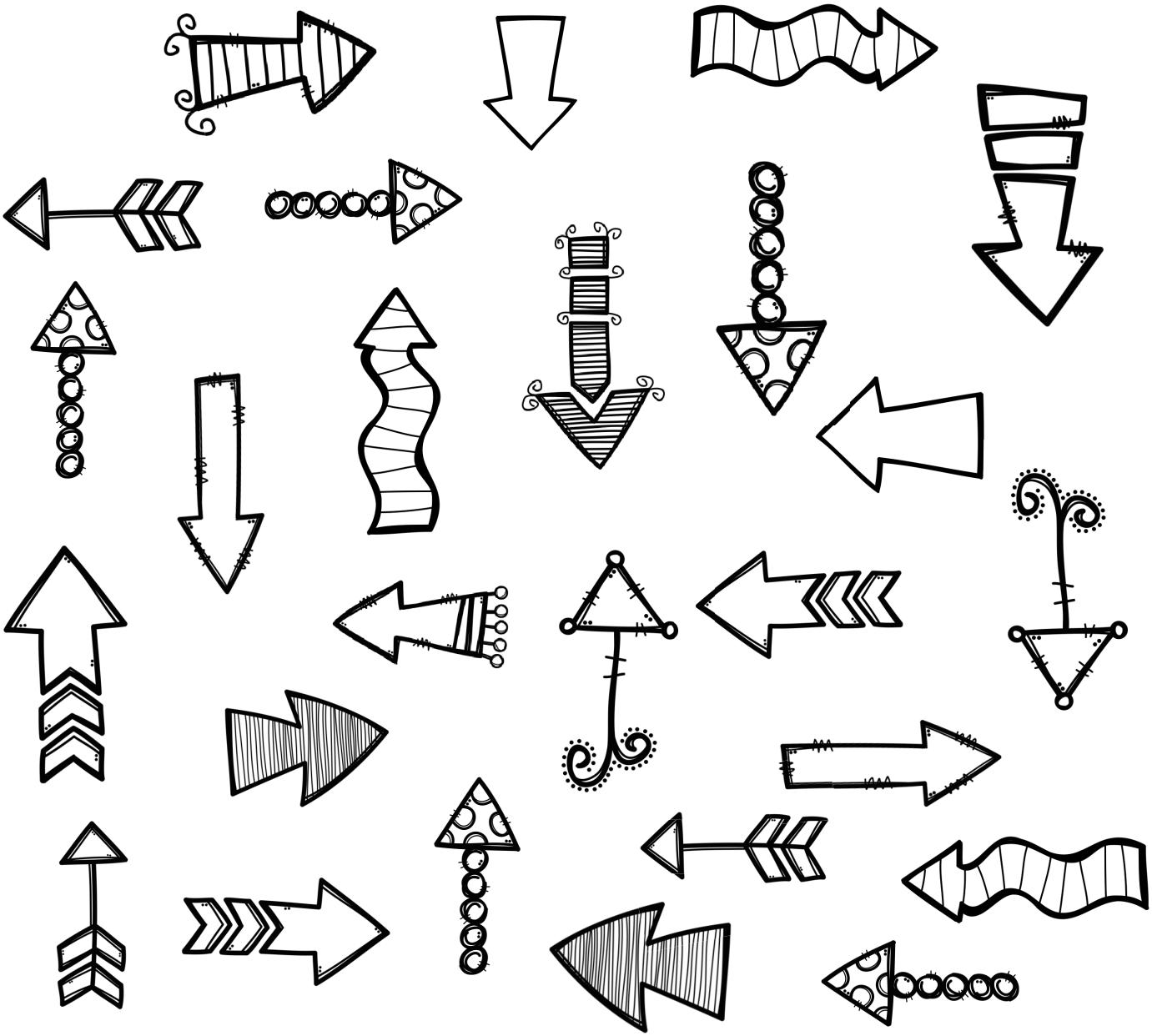

Circle all the arrows pointing in the same direction as this arrow.

Which direction is it pointing? _____

Copyright ©2016 Tools to Grow®, Inc. All rights reserved.

Spatial Relations

WHICH DIRECTION?? – LEVEL 2

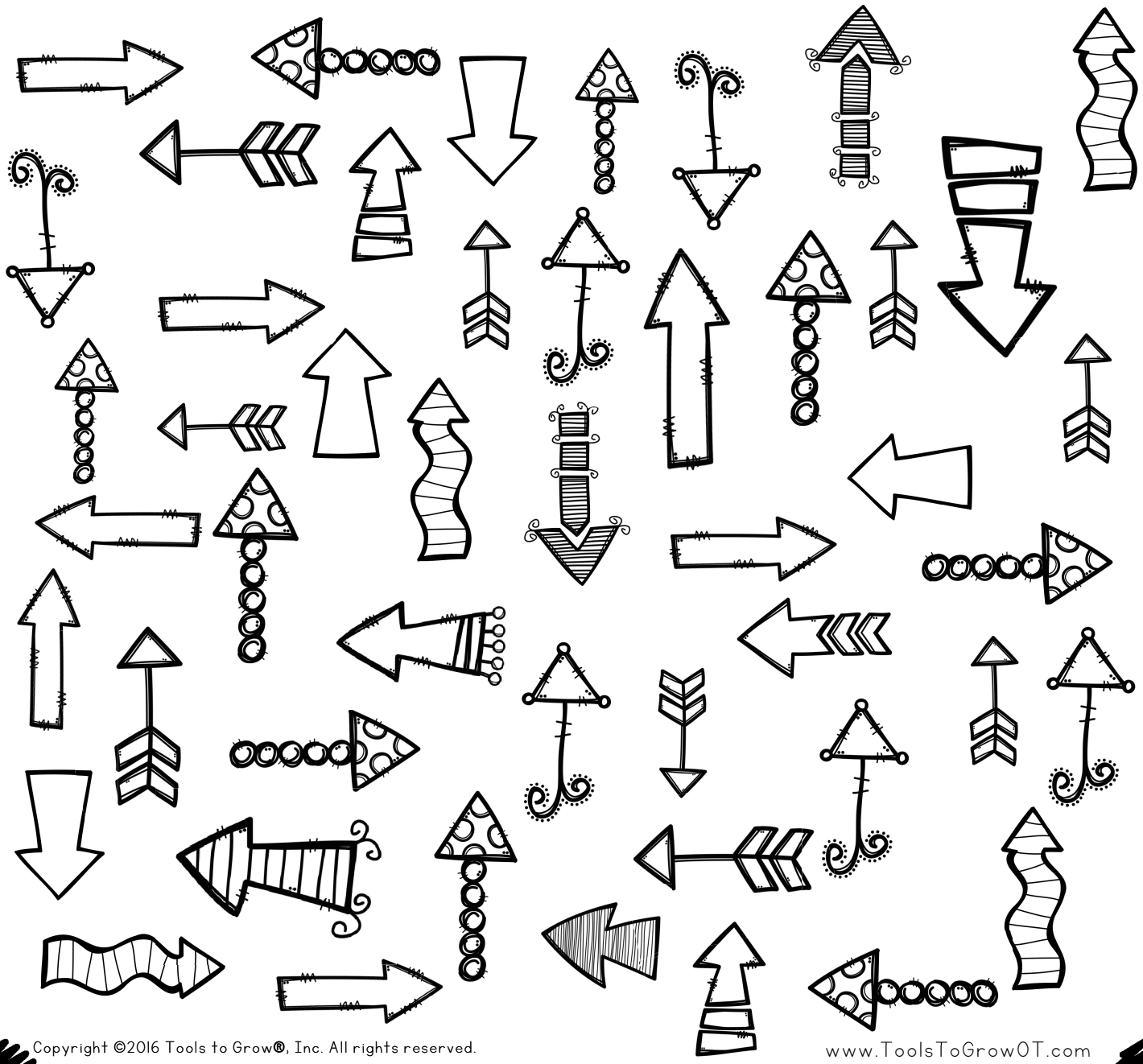

Circle all the arrows pointing in the same direction as this arrow.

Which direction is it pointing? _____

Copyright ©2016 Tools to Grow®, Inc. All rights reserved.